Name: _____ Date: _____

Tell the Time

Directions: Write the time below each clock.

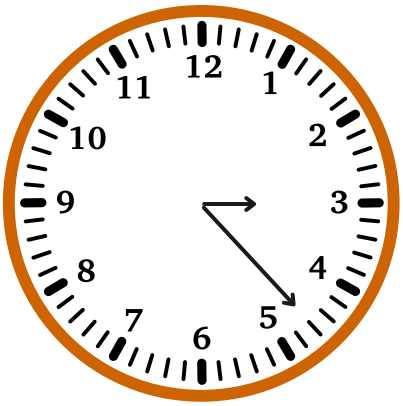

3:23

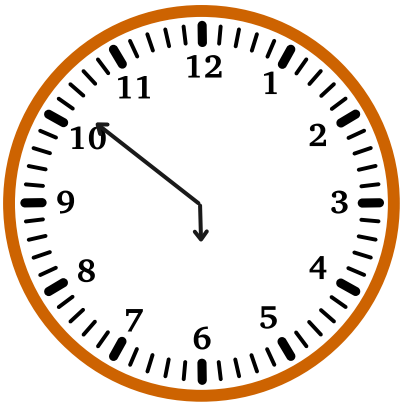

6:51

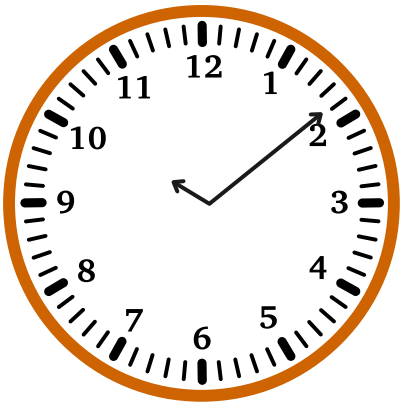

10:09

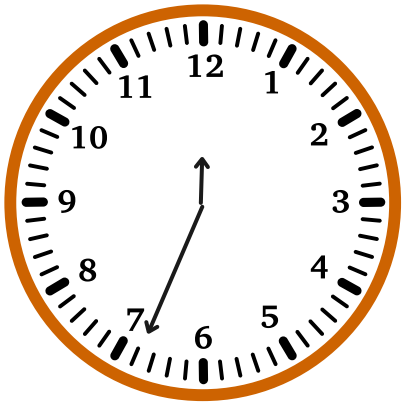

12:34

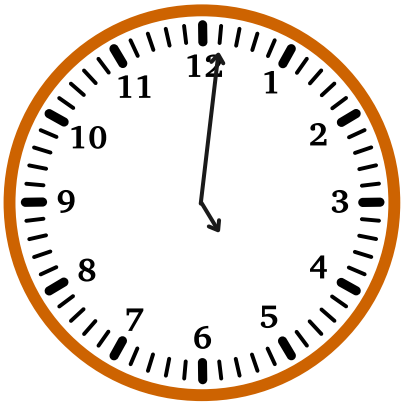

5:01

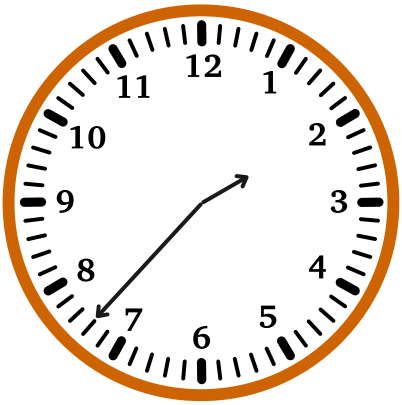

2:37

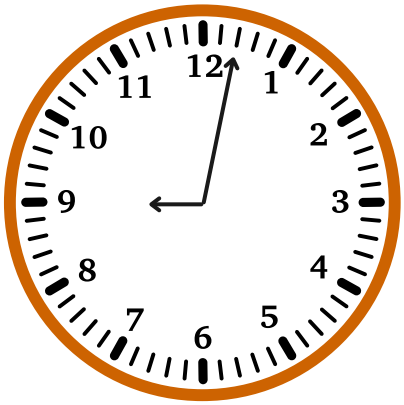

9:02

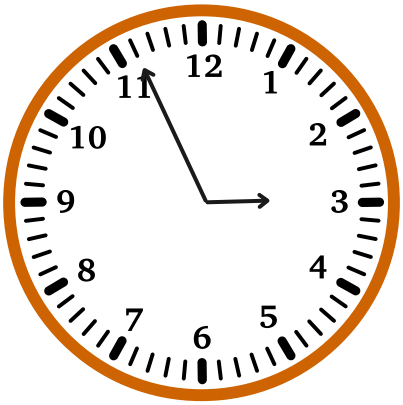

3:56

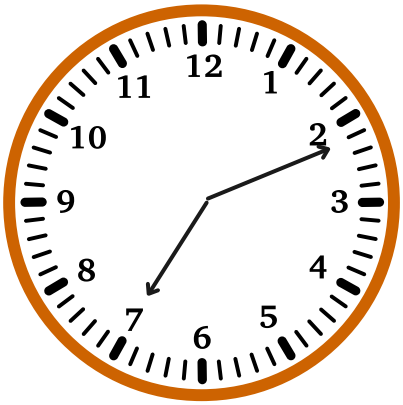

7:11